Exploring the United Kingdom

Worksheet

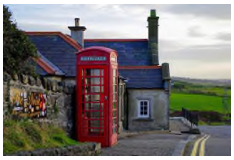

At the airport

Lena is ready to fly to London

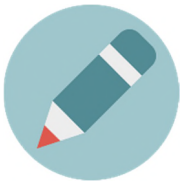

There are many different flights and times at the airport.
Can you draw a clock with the correct time for each flight?

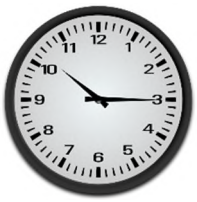

Example:
American Airlines flight to Washington leaves at a quarter past ten.

Swiss flight to Athens leaves at ten to three.	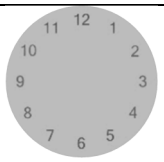
Air Singapore flight to Kuala Lumpur leaves at half past nine.	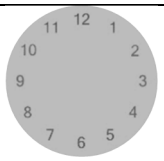
Air Canada flight to Vancouver leaves at twenty past five.	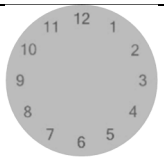
South African Airways flight to Cape Town leaves at four o'clock.	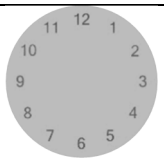
United Airlines flight to Mexico City leaves at five to nine.	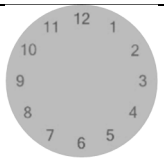
Emirates flight to Abu Dhabi leaves at ten past eleven.	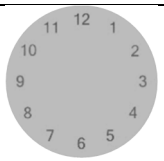

© kiknet

CC BY NC ND

Exploring the United Kingdom

Worksheet

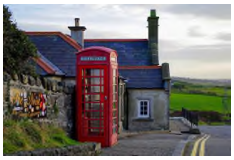

What time is it?

Now try to write down the time with the clock given.

Venezuela Air flight to Caracas leaves at … ……..	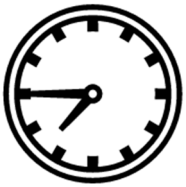
Togo Airlines flight to Lome leaves at … ……..	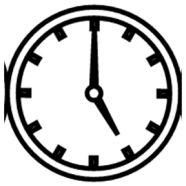
Hungarian Airlines flight to Budapest leaves at … ……..	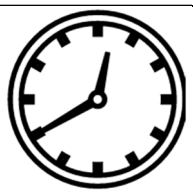
British Airlines flight to London leaves at … ……..	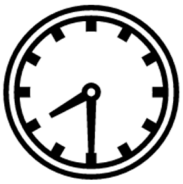
Air Japan flight to Tokyo leaves at … ……..	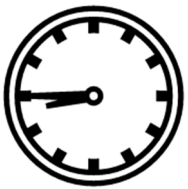
Australian Air flight to Sydney leaves at … ……..	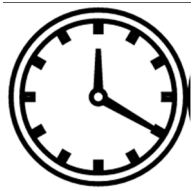
Russian Airlines flight to Moscow leaves at … ……..	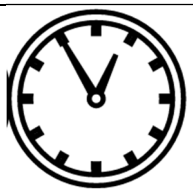

© kiknet